2014-2015 Pre-assessment - Fashion Design

Directions: Use your knowledge of fashion design and the images below to answer the following questions.

1. In fashion design what does the term Croquis refer to? (1 point)
   - ○ A small flower with white or purple pedals
   - ○ A pleat in a woman's skirt line
   - ○ A type of texture that is very thick
   - ◉ A sketch of a blank figure to design cloths onto

2.

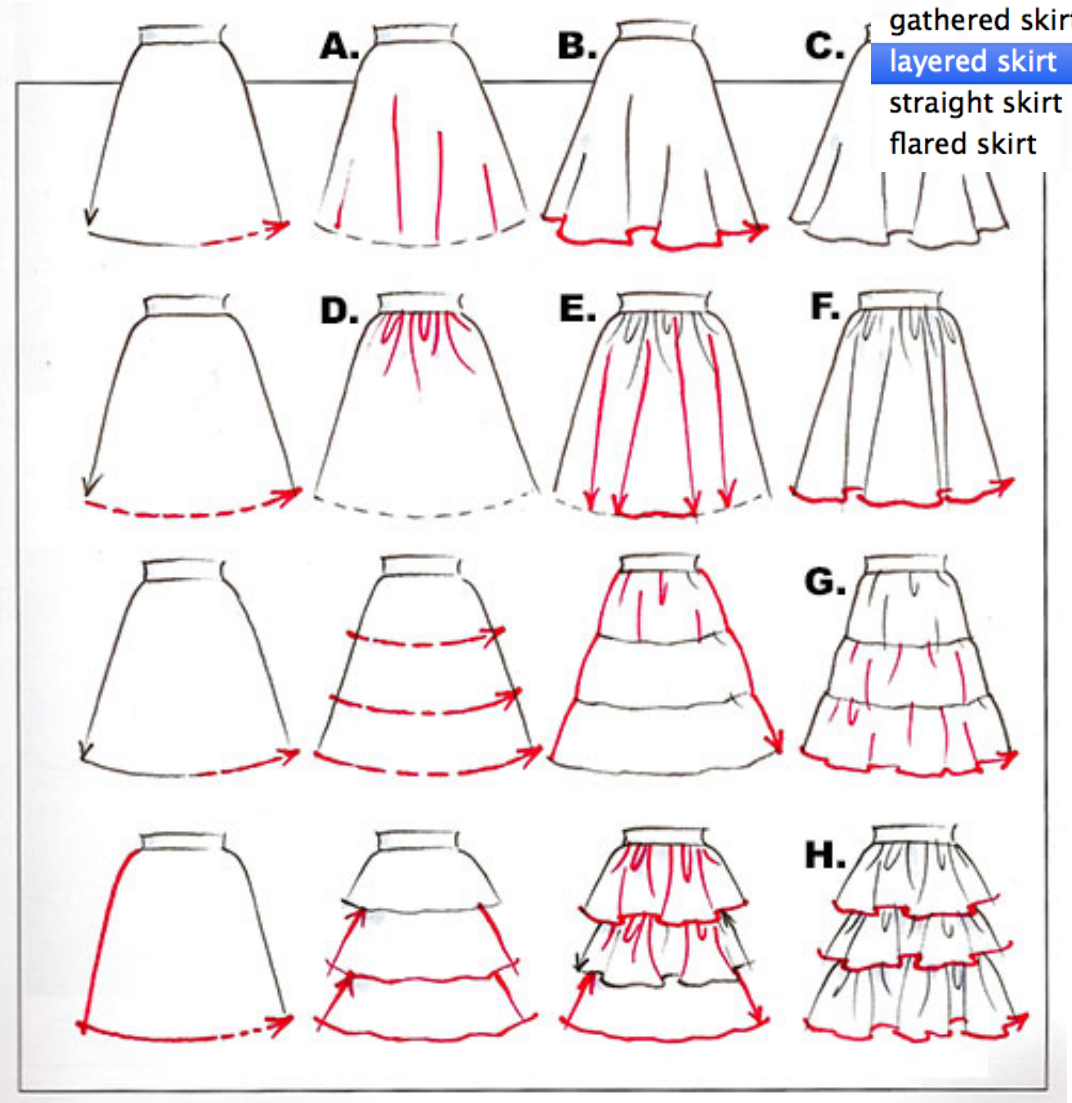

From the image below, identify the type of skirt: Skirt H is called a tiered skirt / gathered skirt / layered skirt / straight skirt / flared skirt (1 point)

3. In fashion design what is a Comprehensive Flat? (1 point)

- ○ A drawing of several fashion figures together in different poses
- ◉ Drawings of clothing showing the structure of the garment; stitch, seams, etc.
- ○ A drawing of a garment template to cut fabric from
- ○ An elongated figure

4.

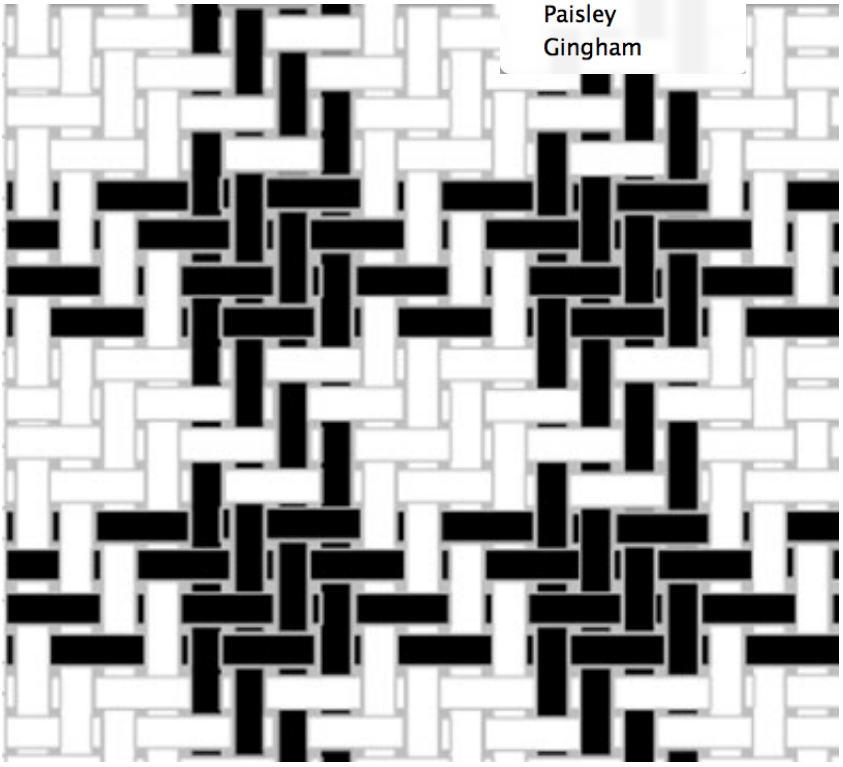

Look carefully at the image below.
What pattern is evident in the weave? (1 point)

- Argyle
- Herringbone
- Hound's Tooth
- Paisley
- Gingham

5. When referring to the figure what does the term **proportion** mean? (1 point)

- ◉ The **relationship** in the size of a figure's parts compared to the
- ○ whole An organization of colors to create harmony and mood in a
- ○ collection The specific type of drawing used to show details of a
- ○ clothing design A common fabric pattern used in fashion

6.

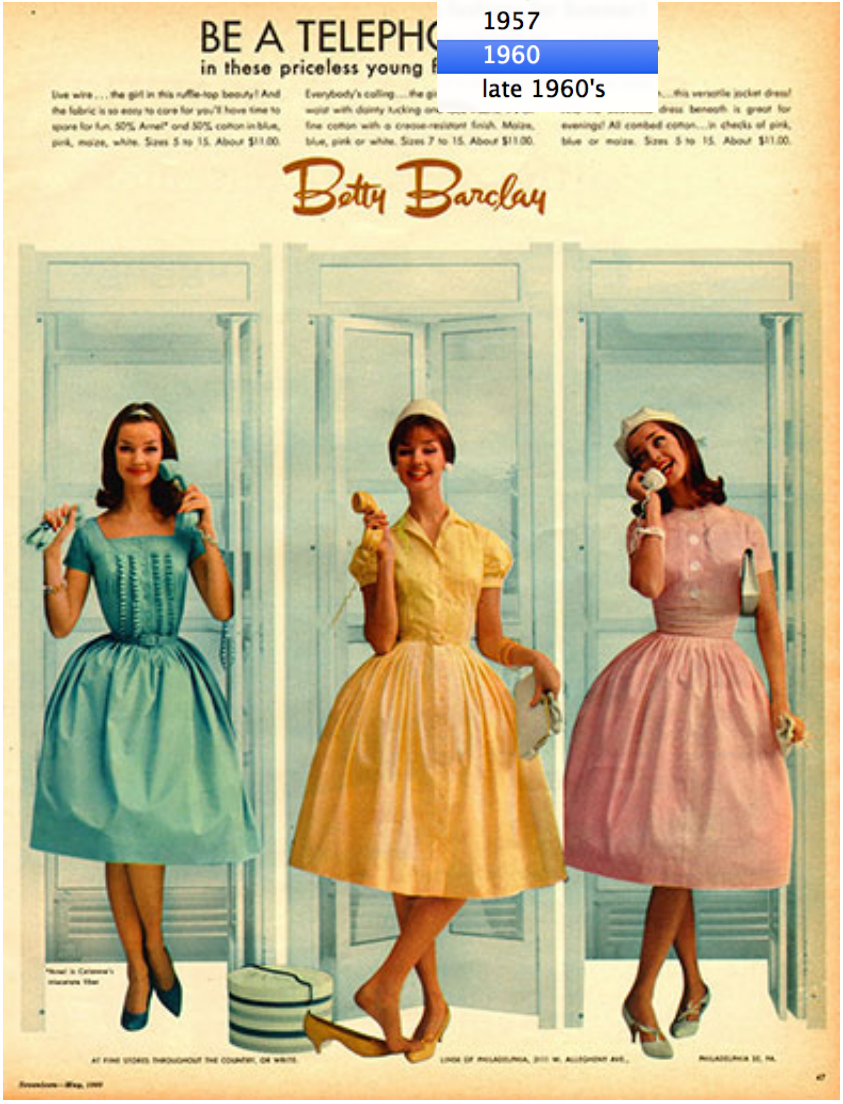

Study the magazine advertisement below.
What time period do you think best matches the design in the advertisement? (1 point)

- late 1940's
- early 1950's
- 1957
- 1960
- late 1960's

7.

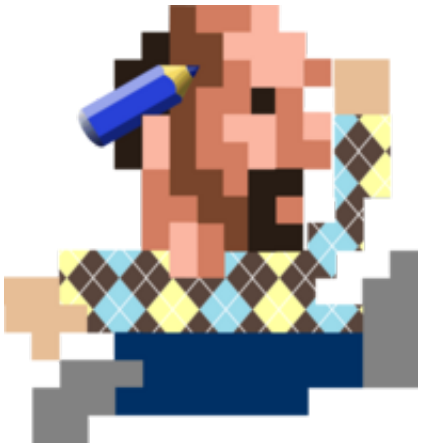

Study the image of the pixel character below.
What pattern is evident on his shirt? (1 point)

- Paisley
- Herringbone
- Hound's Tooth
- Argyle
- Plaid

8.

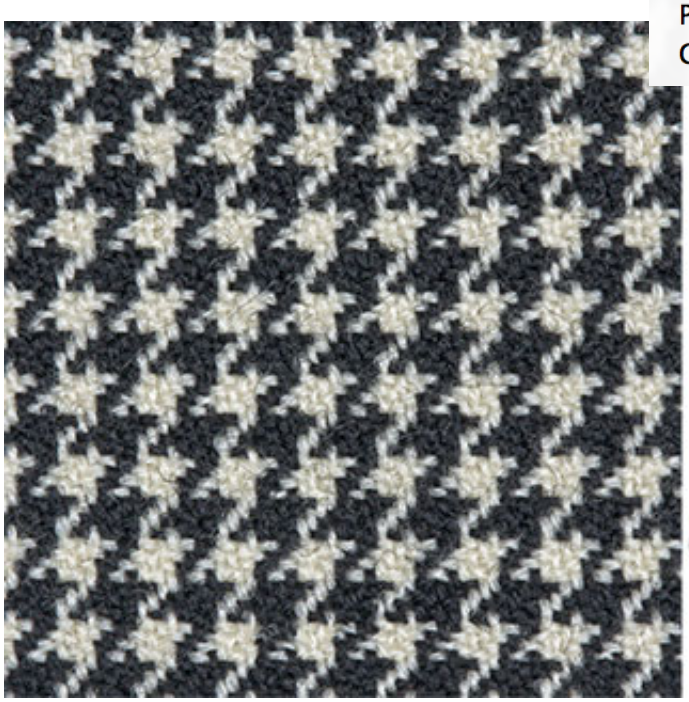

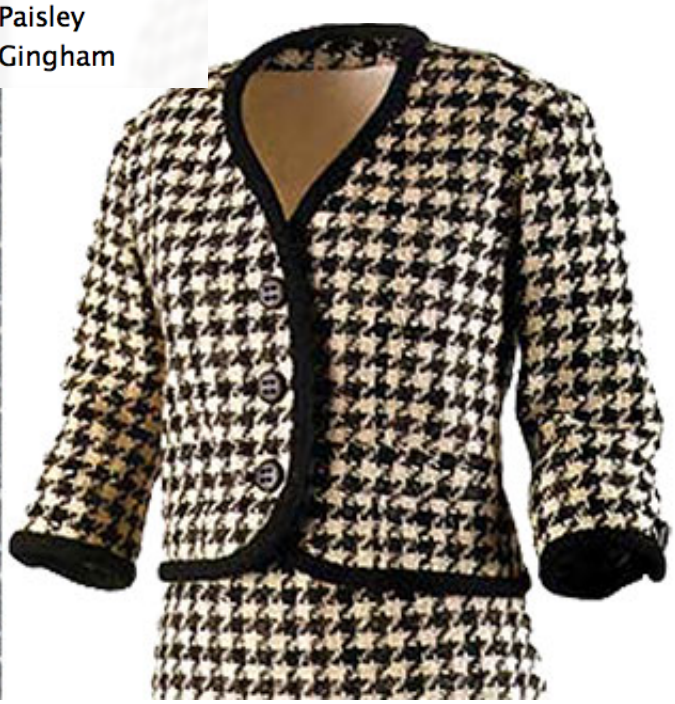

What pattern is represented in the image below? Herringbone / **Hound's Tooth** / Argyle / Paisley / Gingham (1 point)

9.

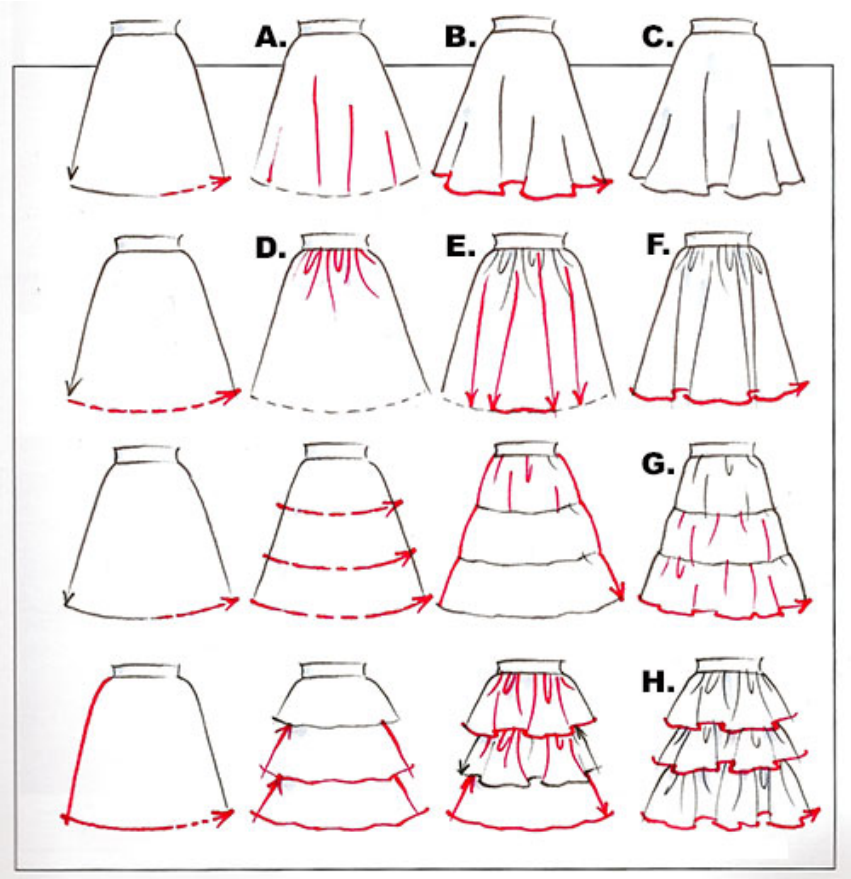

From the image below, identify the type of skirt: Skirt F is called a tiered skirt / **gathered skirt** / layered skirt / straight skirt / flared skirt (1 point)

10.

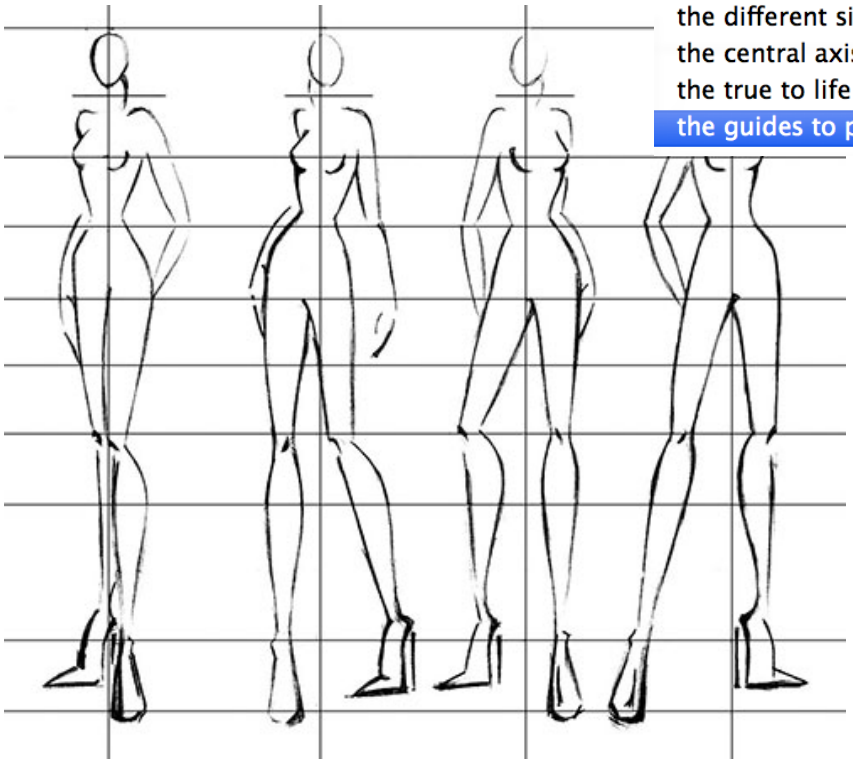

In the image below, the horizontal lines represent (1 point)

- the line of action of the human figure
- the different sizes of a dress design
- the central axis of each figure
- the true to life scale of the human figure
- **the guides to proportions of a fashion figure**

11.

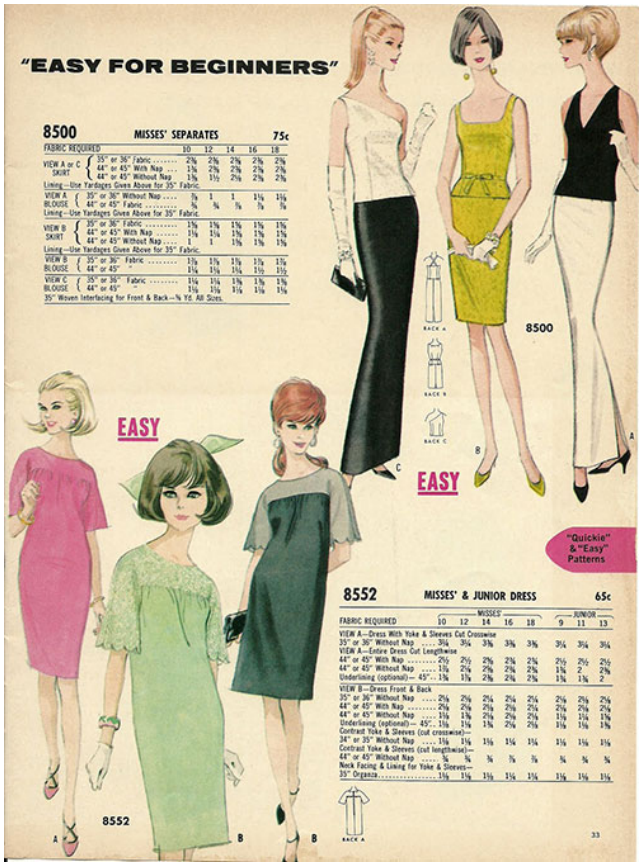

Study the image below. What is the image from? (1 point)

- a fashion magazine ad from the 1960's
- a fashion magazine ad from the 1970's
- **a set of patterns to make dresses from**
- an old sears catalog
- an online add for women's dresses

12.

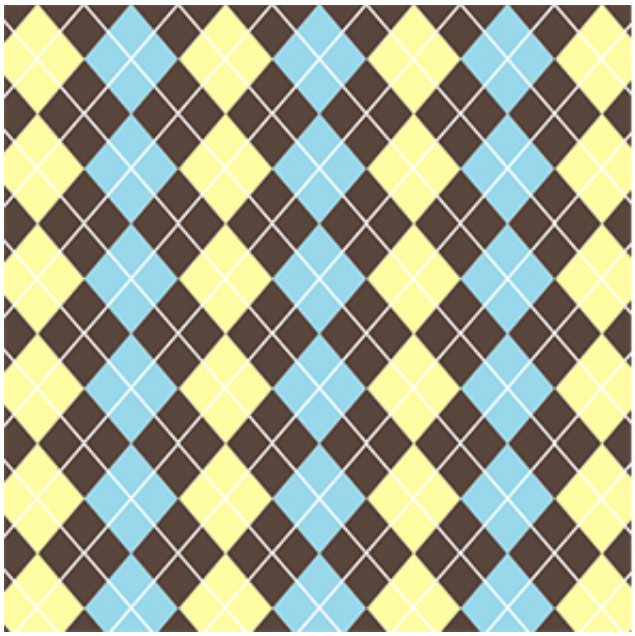

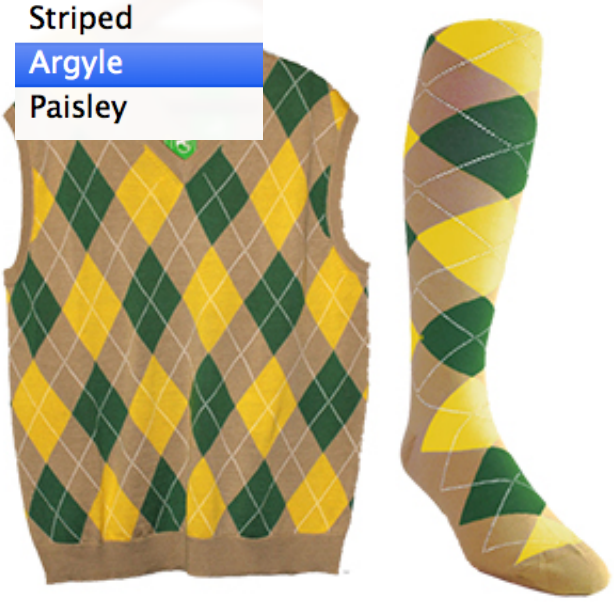

Which pattern is represented in the following image? (1 point)

- Herringbone
- Hound's Tooth
- Striped
- Argyle
- Paisley

13. In fashion design what is a Portfolio Flat? (1 point)

- An organization of colors to create harmony and mood in a collection
- A specific type of drawing used to show details of a clothing design
- A drawing that shows the variety options and styles within a collection
- A blank croquis

14. What pattern is represented in the image below? (1 point)

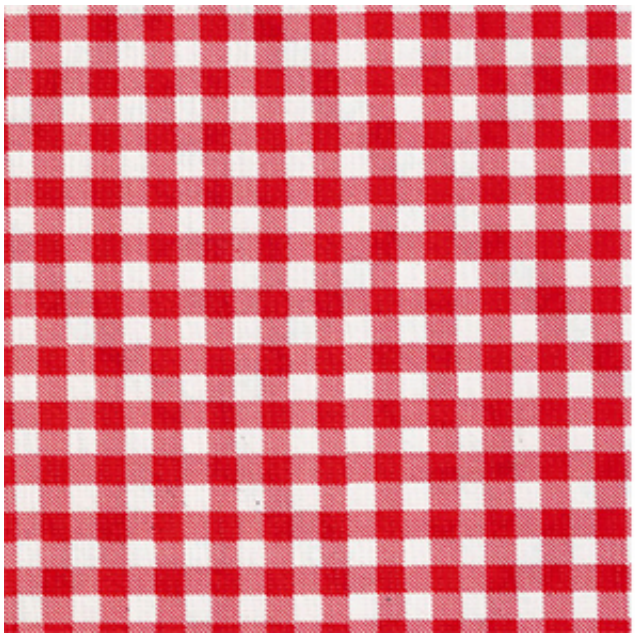

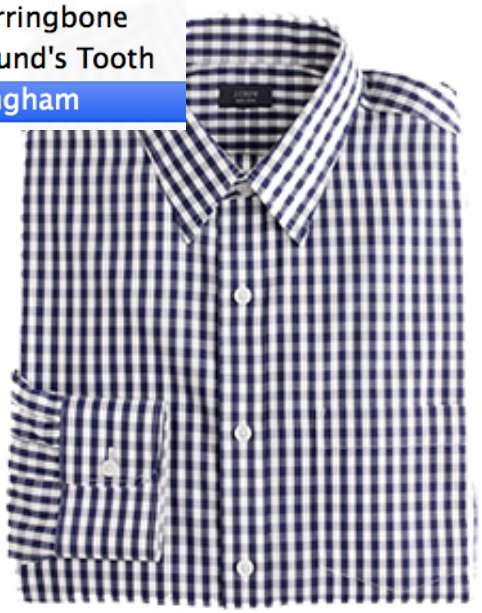

- Argyle
- Paisley
- Herringbone
- Hound's Tooth
- Gingham

15. A millinery is someone who designs (1 point)

- (•) hats
- ( ) shoes
- ( ) umbrellas
- ( ) bags and purses
- ( ) belts and accessories

16.

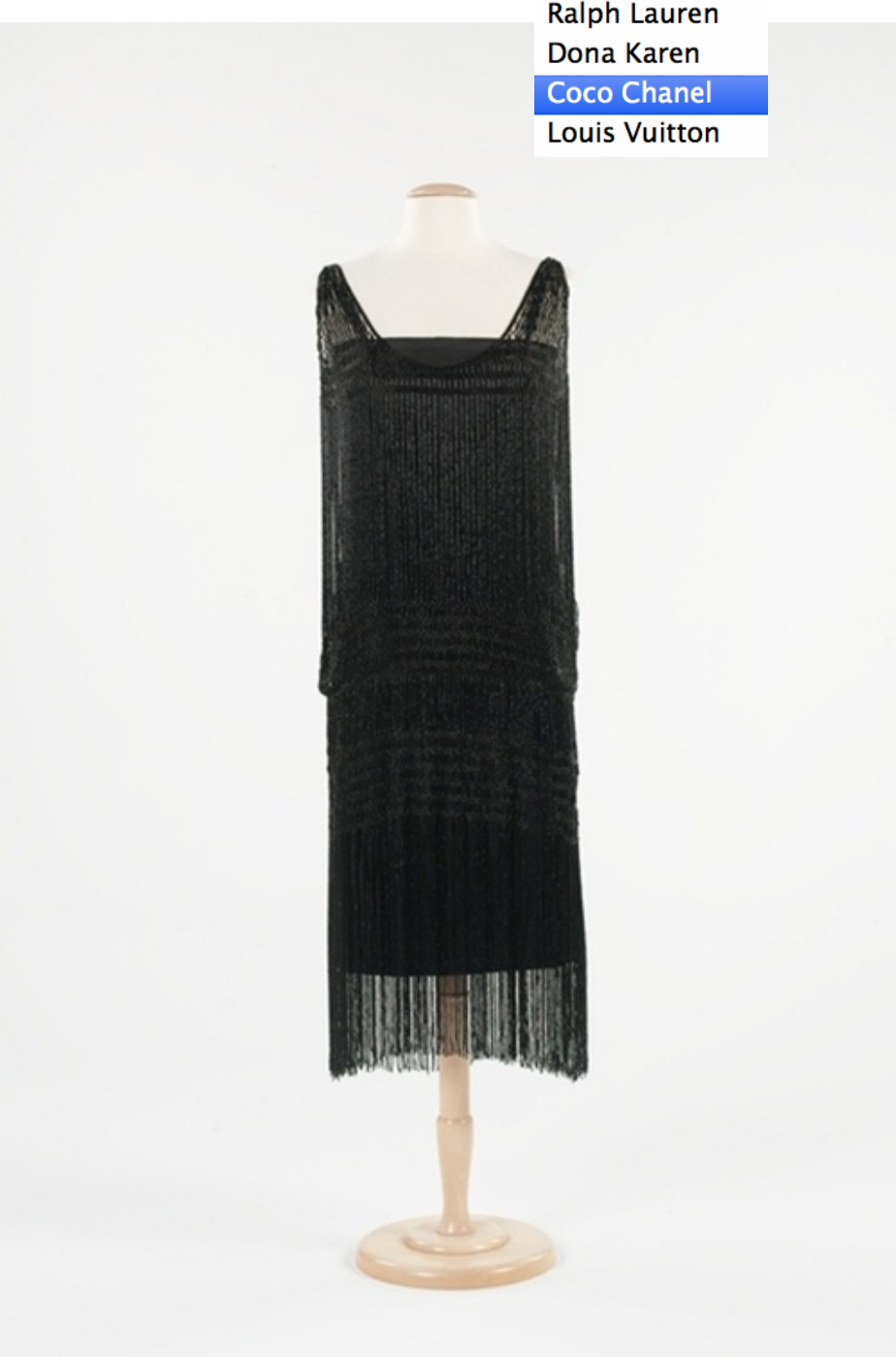

Study the image of the dress below.

What fashion designer created this dress? (1 point)

- Karl Lagerfeld
- Ralph Lauren
- Dona Karen
- Coco Chanel
- Louis Vuitton

17.

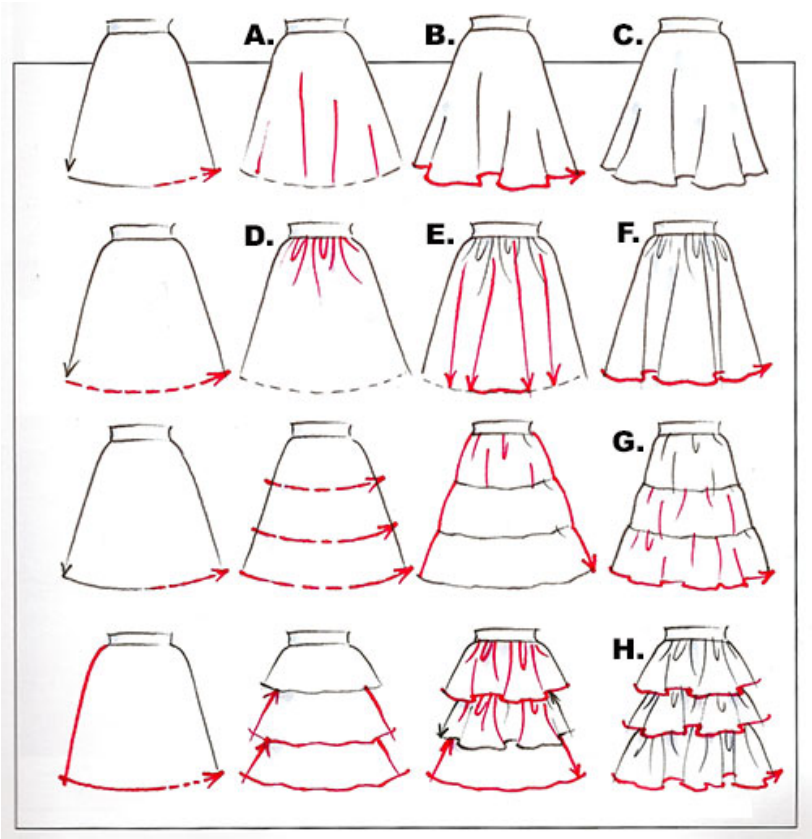

From the image below, identify the type of skirt: Skirt G is called a tiered skirt (1 point)

- tiered skirt
- gathered skirt
- layered skirt
- straight skirt
- flared skirt

18. In fashion design what does the term Flat refer to? (1 point)

- ○ A sketch of a figure to design cloths onto
- ○ A drawing of several fashion figures together in different poses
- ○ A drawing of a Croquis with a fashion design
- ◉ A drawing of clothing laid flat to show details of the garment

19. What is a Stylized Fashion Figure? (1 point)

- ○ A figure in a variety of poses
- ○ A figure with realistic proportions
- ◉ An elongated figure
- ○ A figure combined with flats

20.

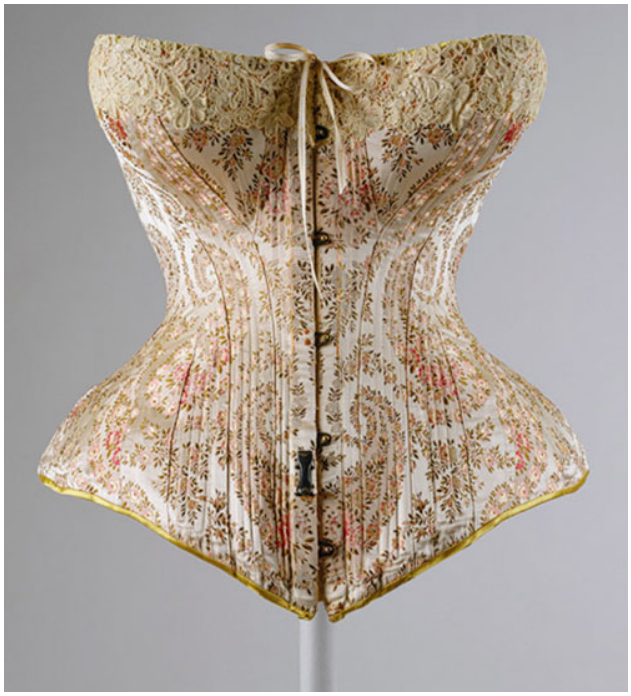

Using your knowledge of fashion design
what is the name of the garment depicted below?

- a petticoat
- a 1920's swimsuit
- a bodice
- a bustle
- a corset

(1 point)

21.

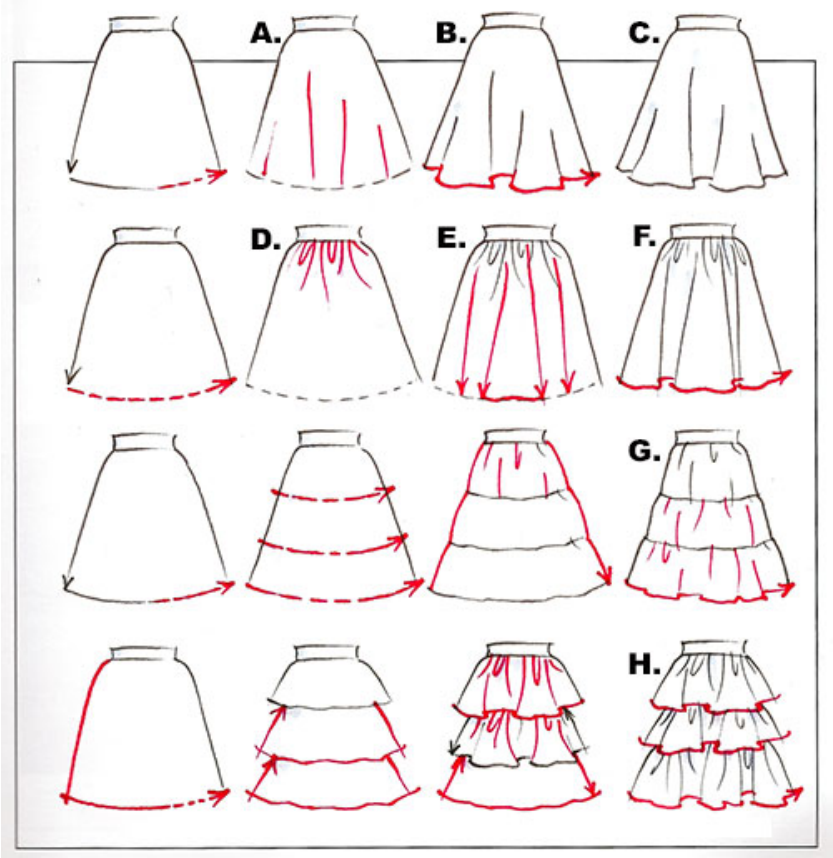

In the image below, the elements highlighted in red on skirt D are called

- folds
- gathers
- seams
- hemlines
- tiers

(1 point)

22.

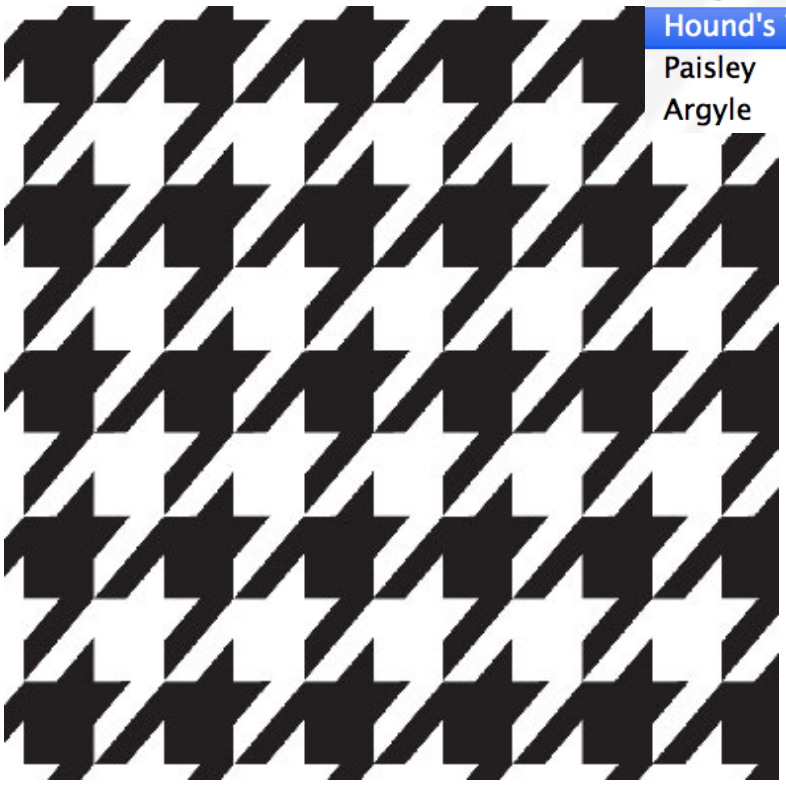

What pattern is represented in the image below? (1 point)

- Herringbone
- Gingham
- Hound's Tooth
- Paisley
- Argyle

23.

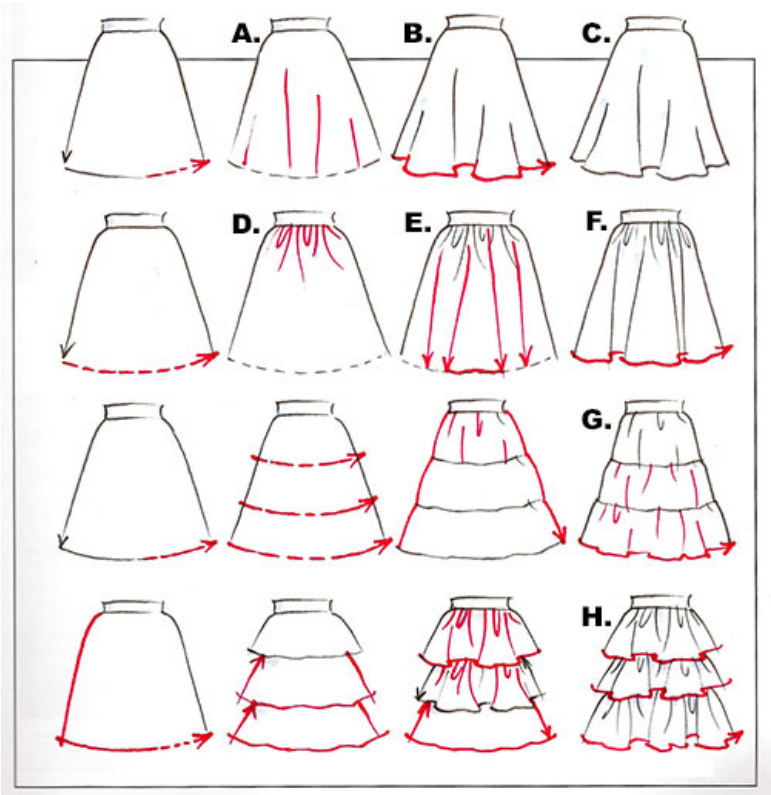

From the image below, identify the type of skirt: Skirt C is called a (1 point)

- tiered skirt
- gathered skirt
- layered skirt
- straight skirt
- flared skirt

24.

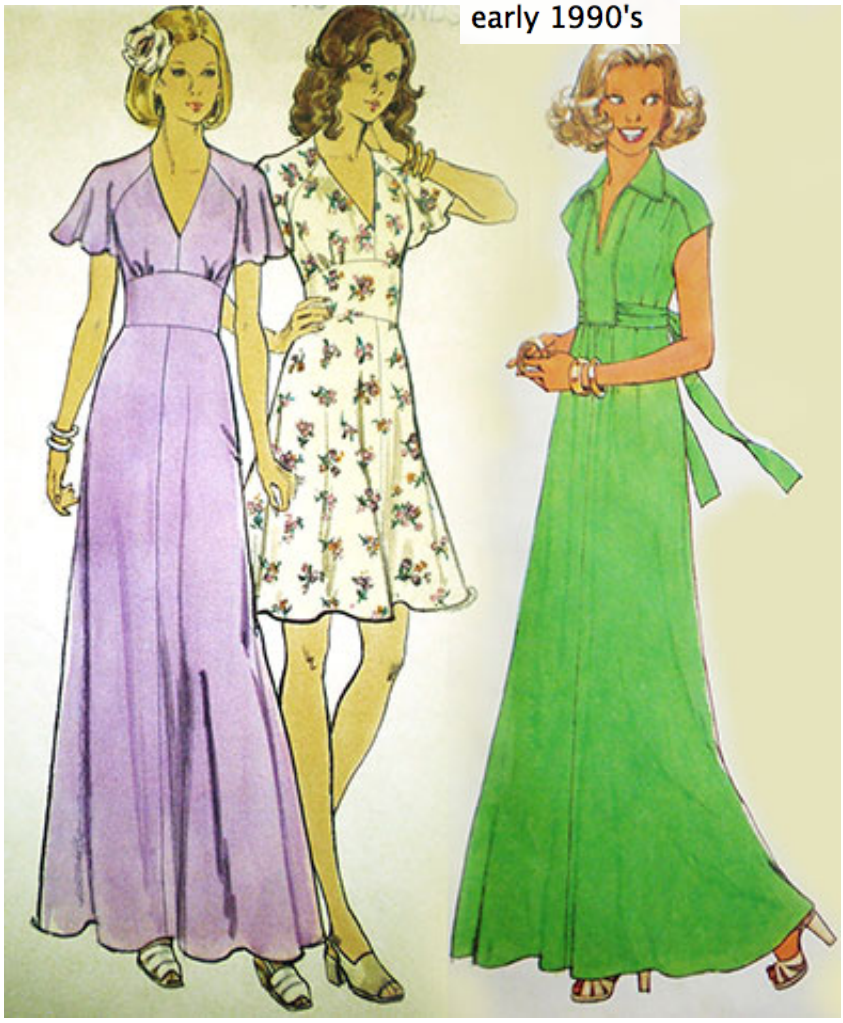

Study the magazine advertisement below.
What time period do you think best matches the design in the advertisement? (1 point)

- late 1950's
- early 1960's
- 1970's
- late 1980's
- early 1990's

25. What is a figure drawing? (1 point)

- ○ A drawing of an object
- ○ A drawing of several objects under direct light
- ○ A template of the design to cut fabric from
- ◉ A drawing of a person